albaeducacion

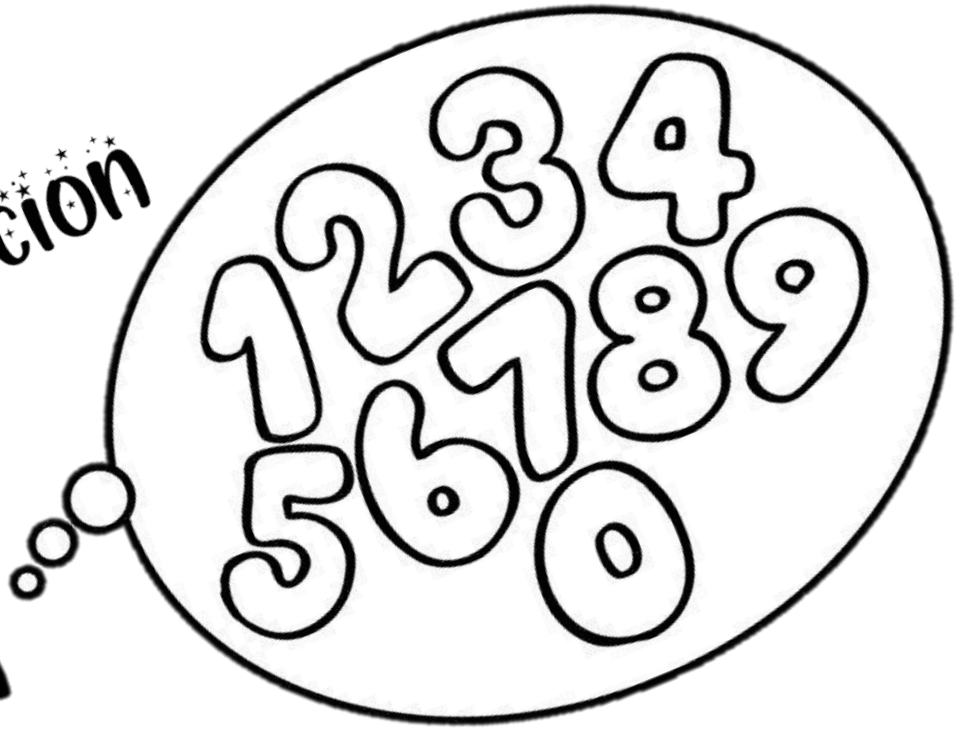

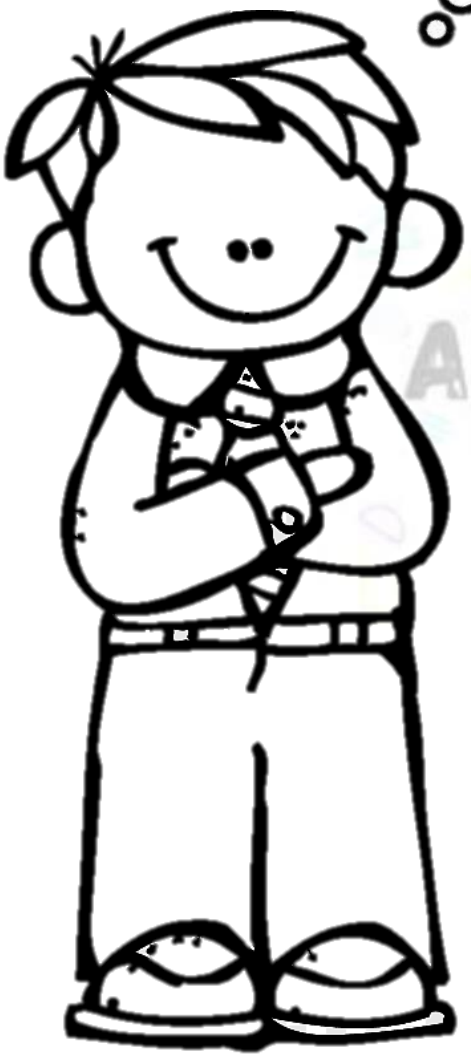

Cuadernillo de numeros

1-20

Nombre:_____

albaeducacion

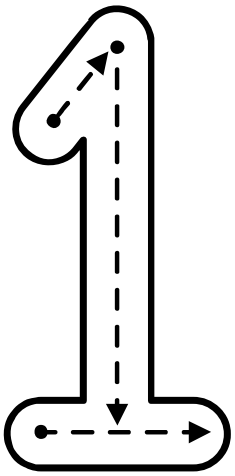

Encuentra el 1

1	3	4	1	2	4
5	6	1	0	1	2
3	1	2	3	1	4

Coloca la cantidad

Repasa

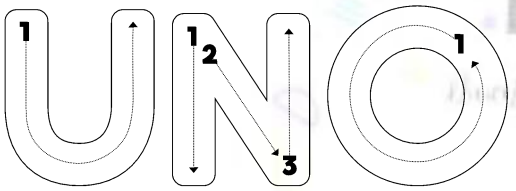

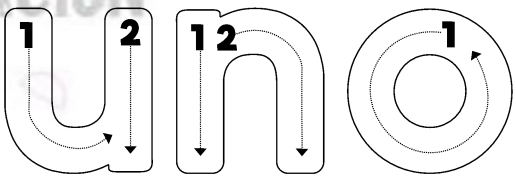

Anterior

Posterior

1

-1

+1

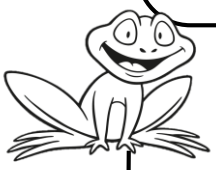

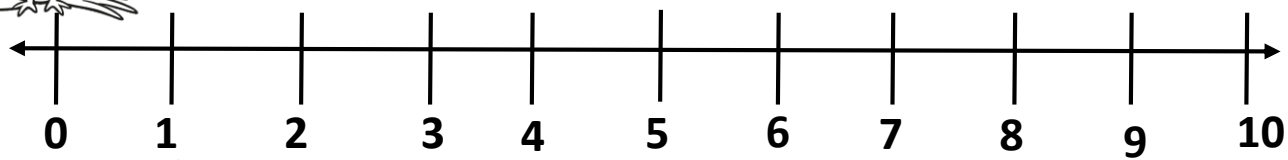

Recta Numérica

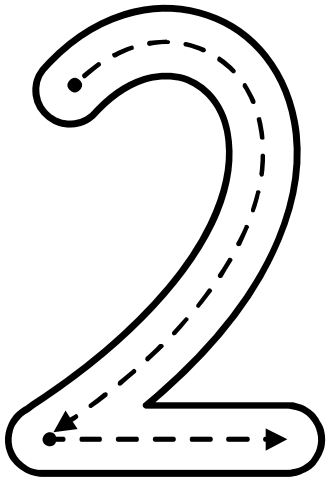

Encuentra el 2

2	3	4	2	2	4
5	6	2	0	2	2
3	1	2	3	2	4

Coloca la cantidad

Repasa

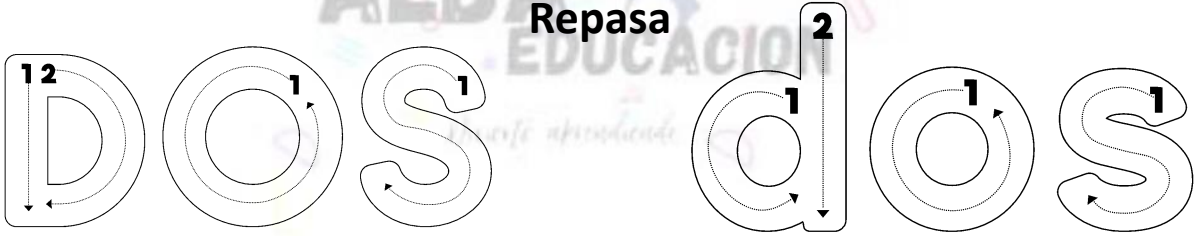

Anterior

Posterior

2

-1

+1

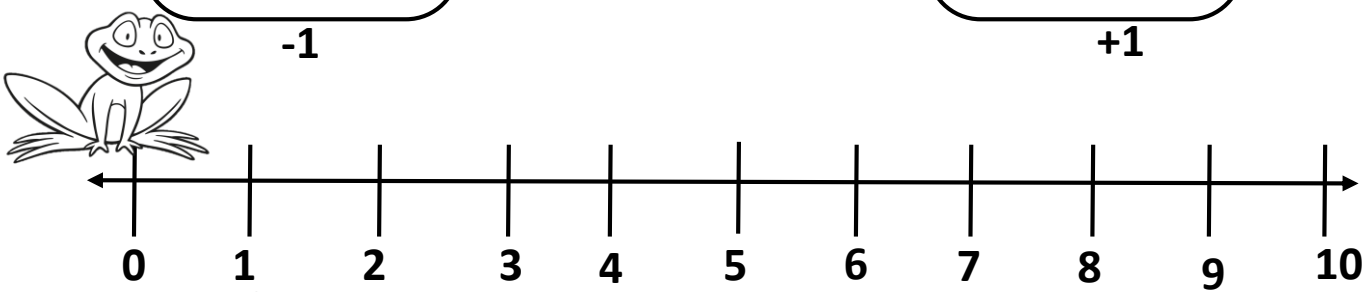

Recta Numérica

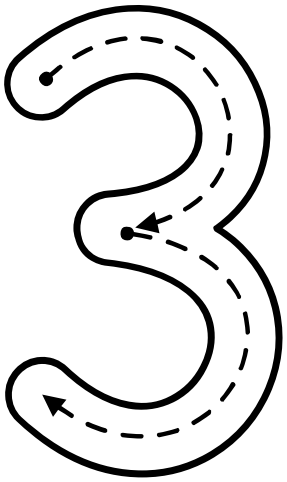

Encuentra el 3

1	3	4	3	2	4
5	6	3	0	3	2
3	3	2	3	3	4

Coloca la cantidad

Repasa

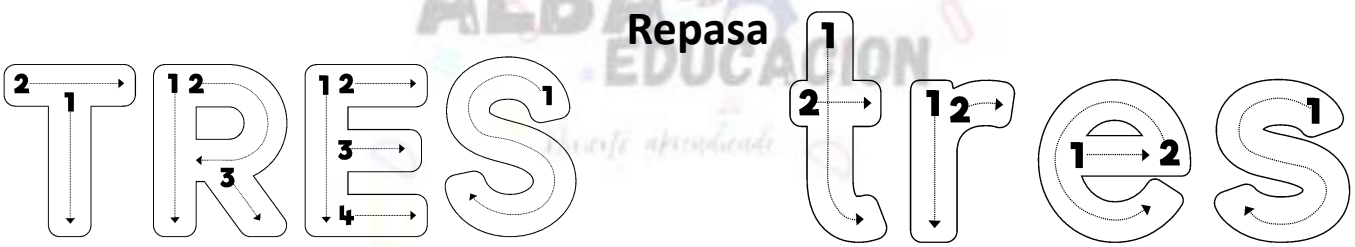

Anterior

Posterior

3

-1

+1

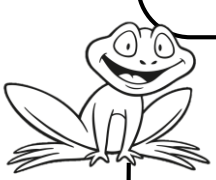

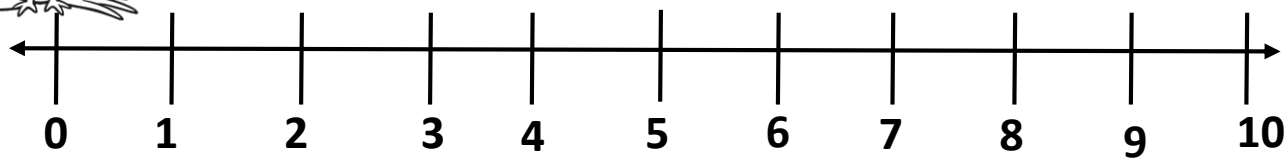

Recta Numérica

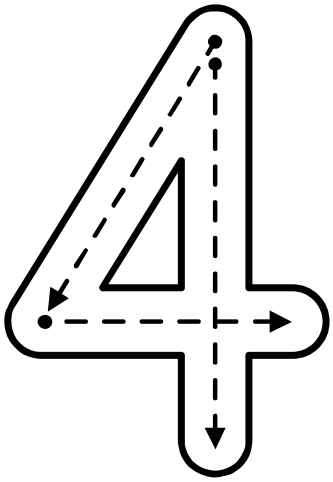

Encuentra el 4

4	3	4	4	2	4
5	6	4	0	4	2
3	4	2	3	1	4

Coloca la cantidad

Repasa

CUATRO cuatro

Anterior

Posterior

4

-1

+1

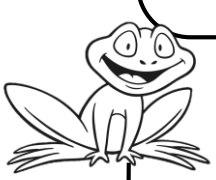

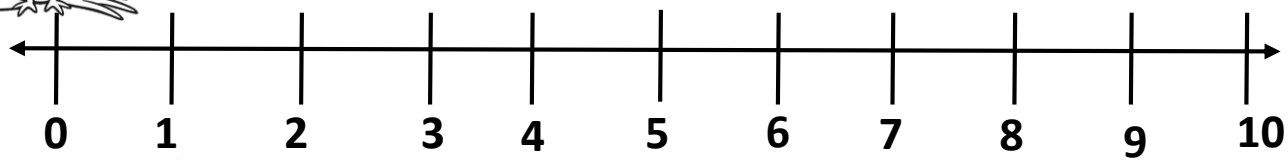

Recta Numérica

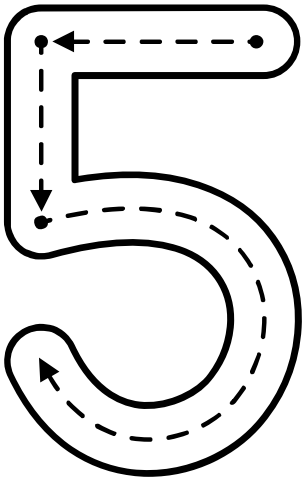

Encuentra el 5

5	3	4	5	2	4
5	6	1	0	5	2
3	5	2	3	5	4

Coloca la cantidad

Repasa

CINCO cinco

Anterior

Posterior

5

-1

+1

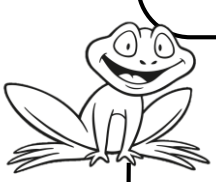

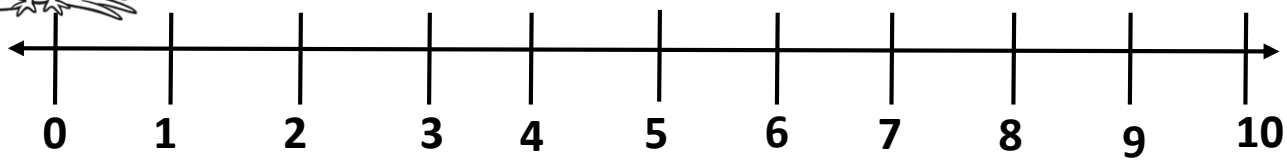

Recta Numérica

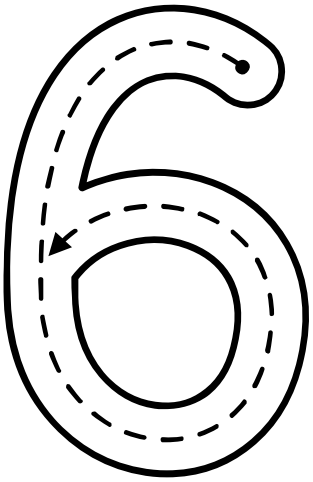

Encuentra el 6

6	3	4	6	2	4
5	6	1	0	6	2
3	6	2	3	6	4

Coloca la cantidad

Repasa

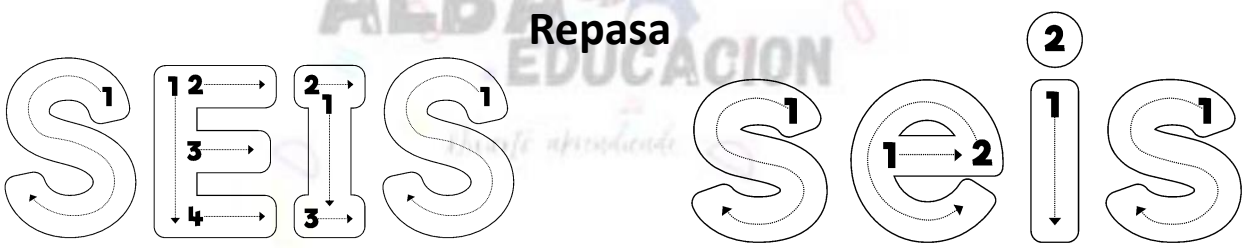

Anterior

Posterior

6

-1

+1

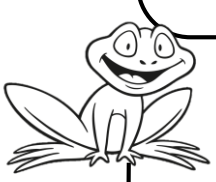

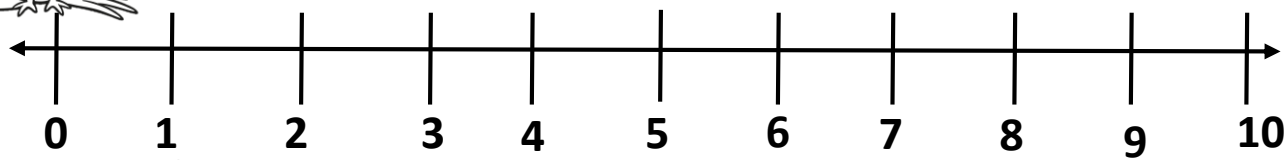

Recta Numérica

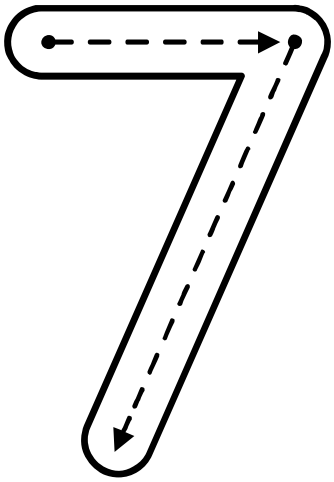

Encuentra el 7

7	3	4	7	2	4
5	6	7	0	7	2
3	7	2	3	7	1

Coloca la cantidad

Repasa

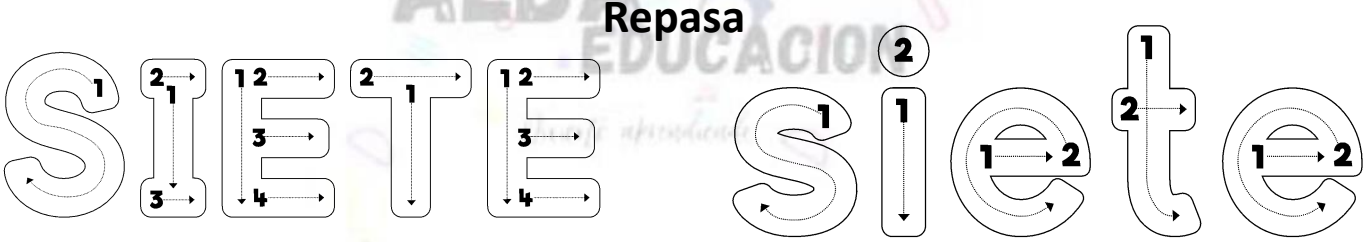

Anterior

Posterior

7

-1

+1

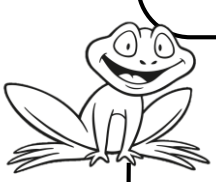

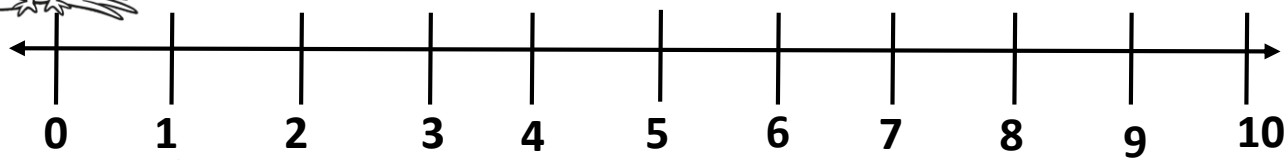

Recta Numérica

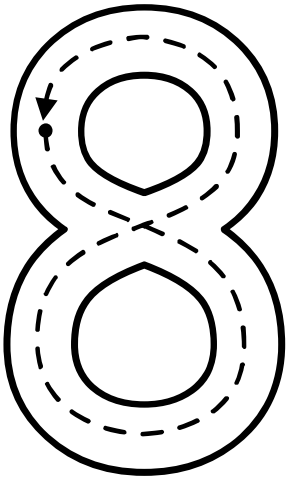

Encuentra el 8

8	3	4	8	2	4
5	6	8	0	8	2
3	8	2	3	8	4

Coloca la cantidad

Repasa

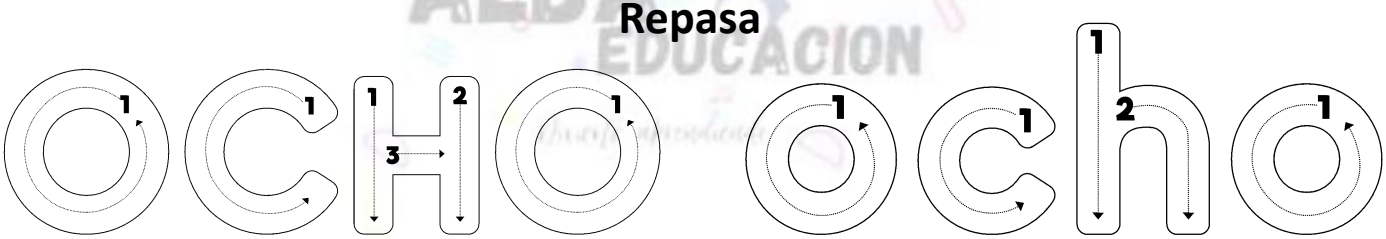

Anterior

Posterior

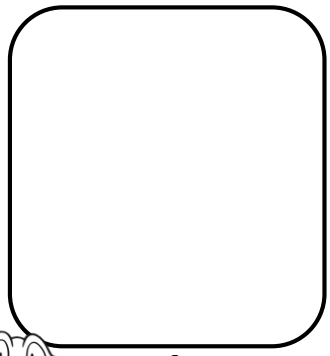

8

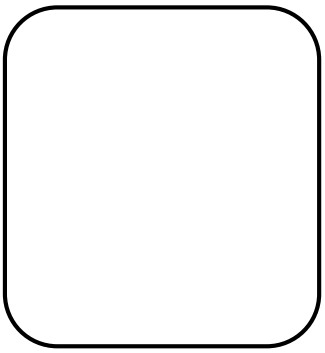

-1

+1

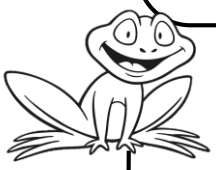

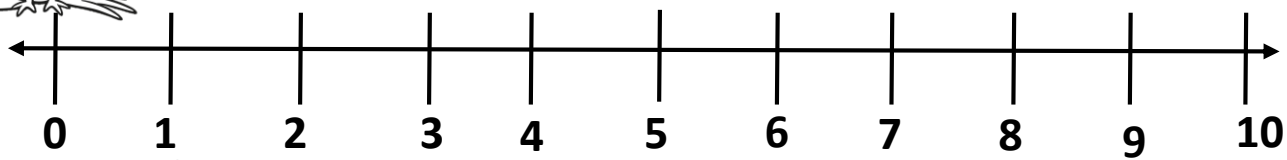

Recta Numérica

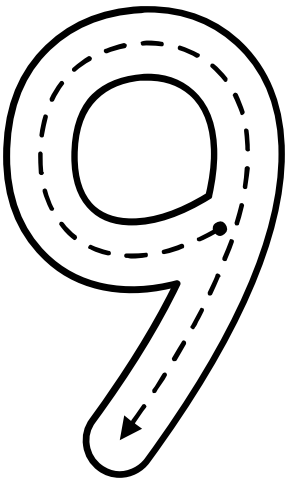

Encuentra el 9

9	3	4	9	2	4
5	6	9	0	9	2
3	9	2	3	9	4

Coloca la cantidad

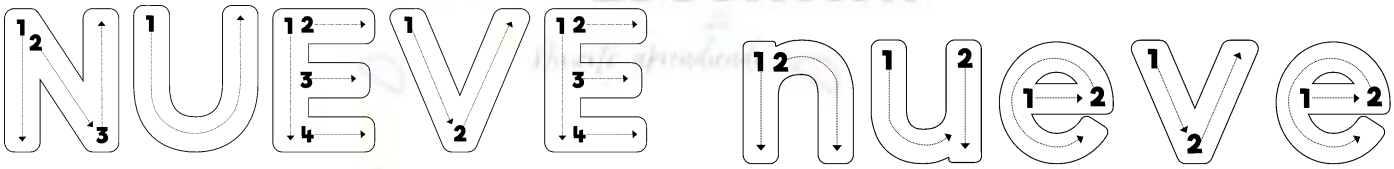

Repasa

Anterior

Posterior

9

-1

+1

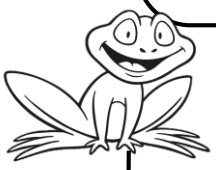

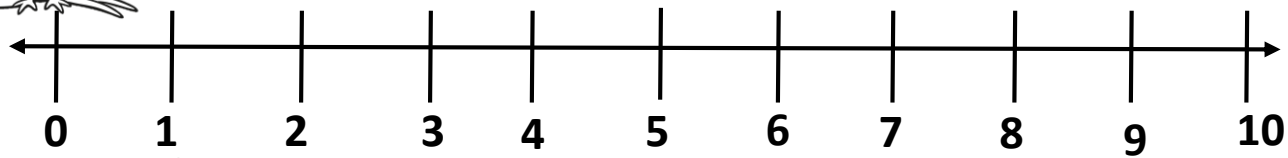

Recta Numérica

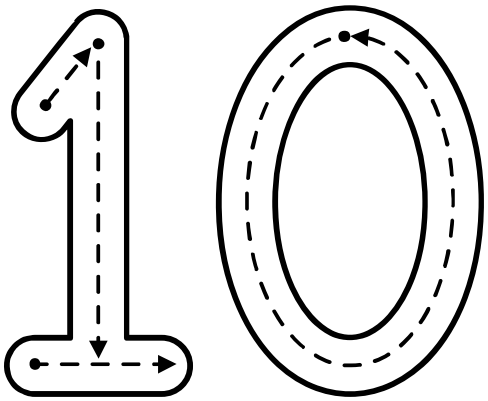

Encuentra el 10

10 3 4 2 4

5 6 10 0 10

3 10 2 3 10

Coloca la cantidad

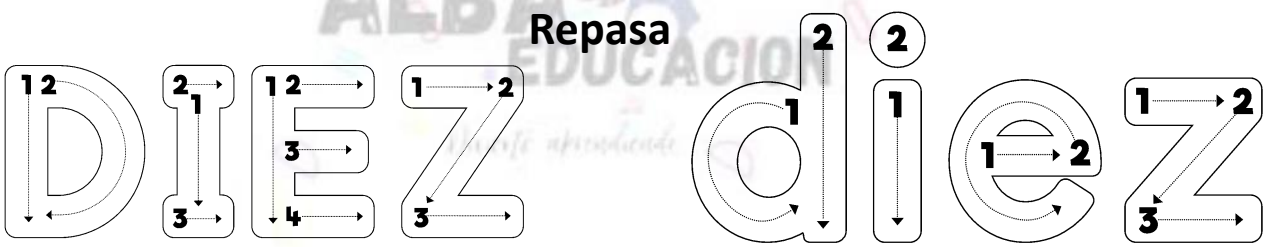

Repasa

Anterior

Posterior

10

-1

+1

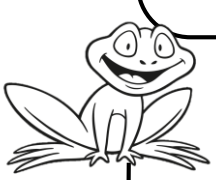

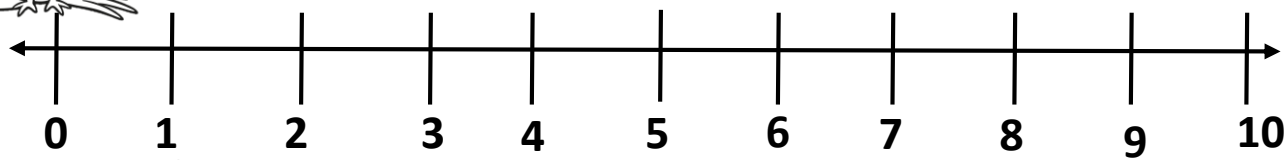

Recta Numérica

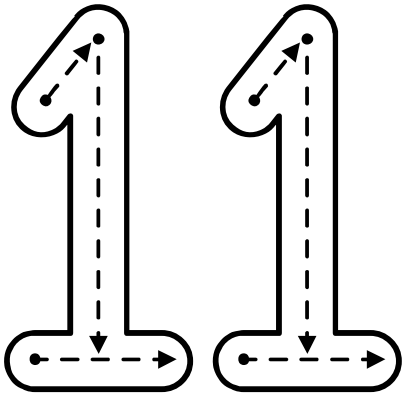

Encuentra el 11

11	13	14	11	10
15	14	11	10	18
19	11	10	11	10

Coloca la cantidad

Repasa

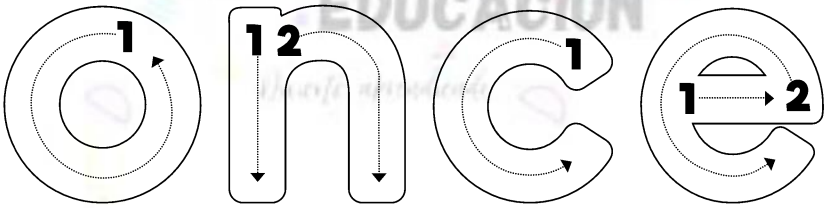

Anterior **Posterior**

11

-1 **+1**

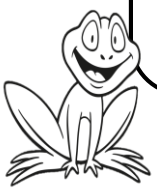

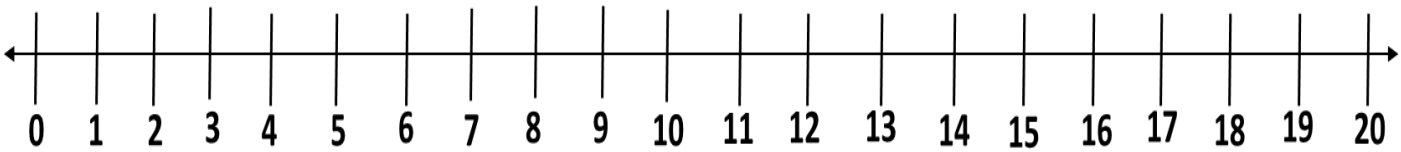

Recta Numérica

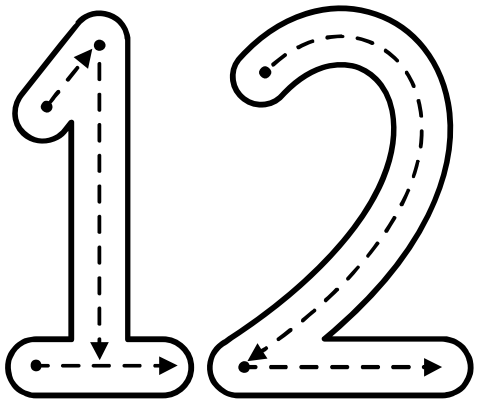

Encuentra el 12

12	13	14	12	10
12	14	12	10	18
19	12	10	12	10

Coloca la cantidad

Repasa

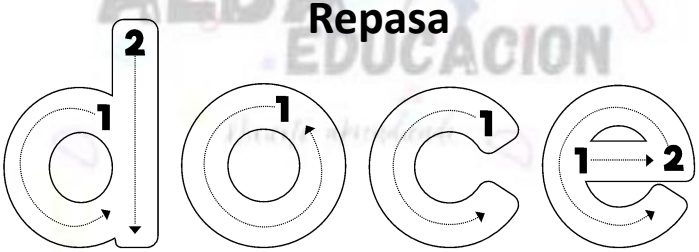

Anterior

Posterior

12

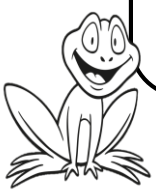

-1

+1

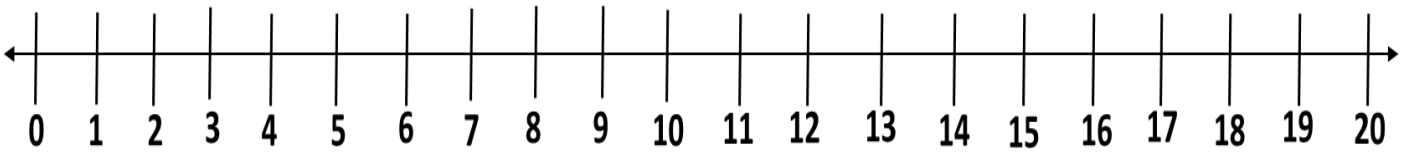

Recta Numérica

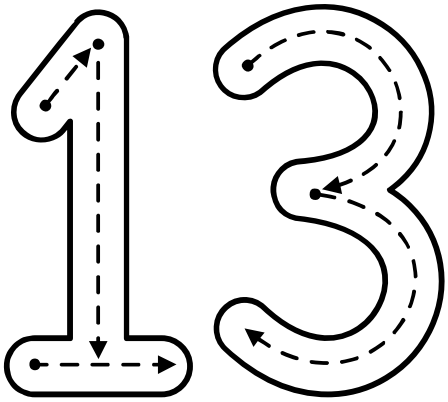

Encuentra el 13

12	13	14	13	10
13	14	12	13	18
19	13	10	13	10

Coloca la cantidad

Repasa

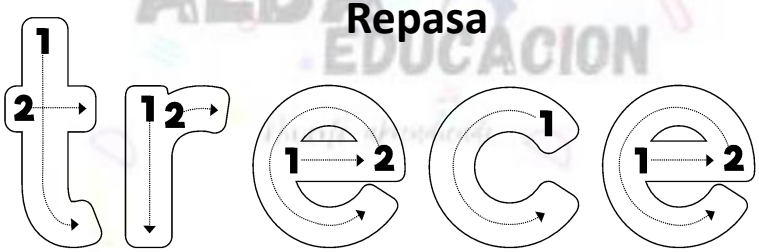

Anterior

Posterior

13

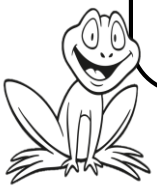

-1

+1

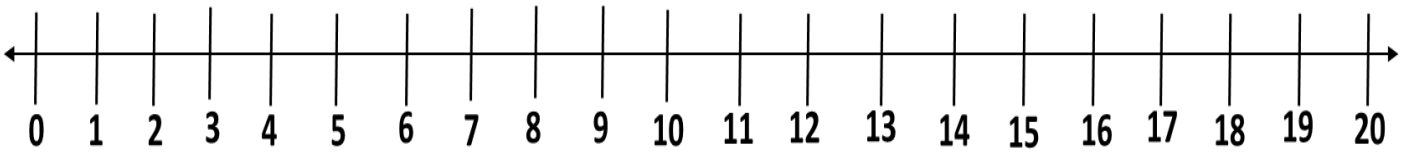

Recta Numérica

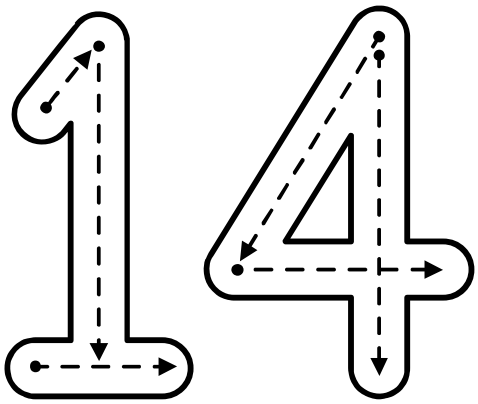

Encuentra el 14

14	13	14	13	10
13	14	12	14	18
19	14	10	14	10

Coloca la cantidad

Repasa

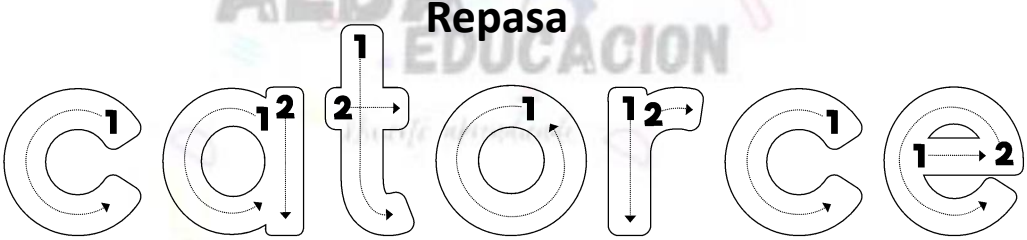

Anterior

Posterior

14

-1

+1

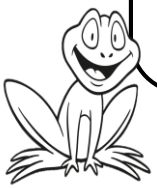

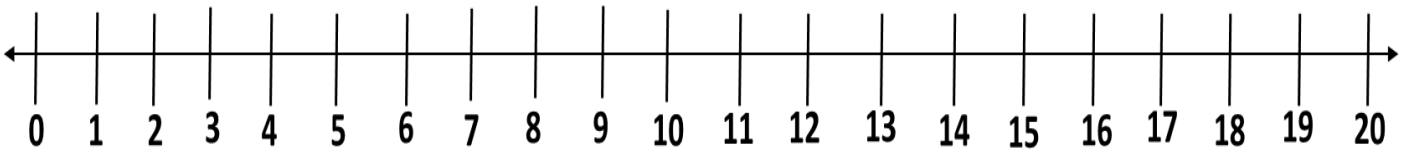

Recta Numérica

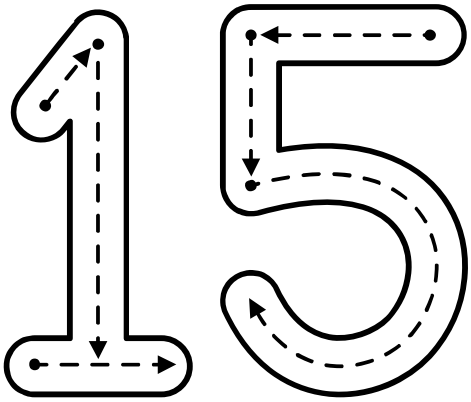

Encuentra el 15

15	13	14	15	10
13	15	12	14	15
15	14	10	15	10

Coloca la cantidad

Repasa

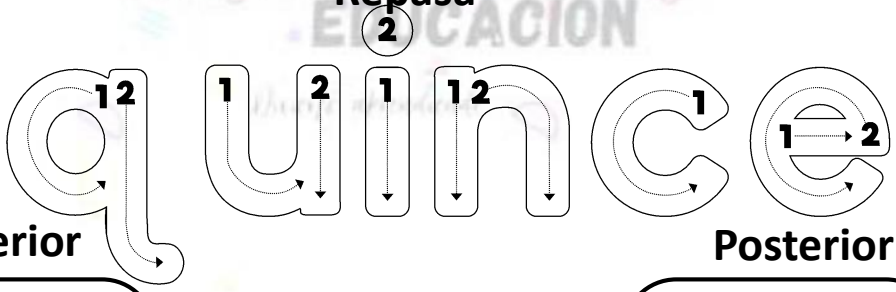

Anterior

Posterior

15

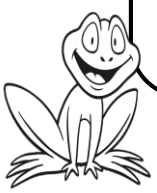

-1

+1

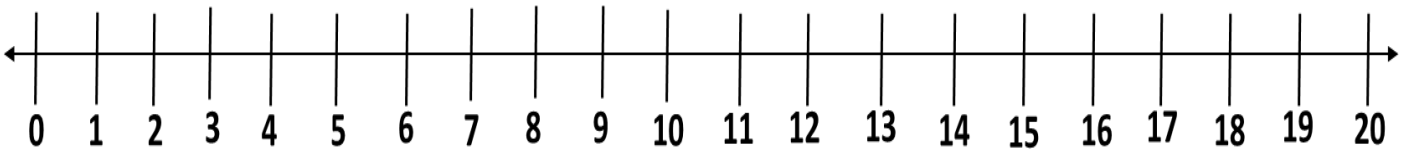

Recta Numérica

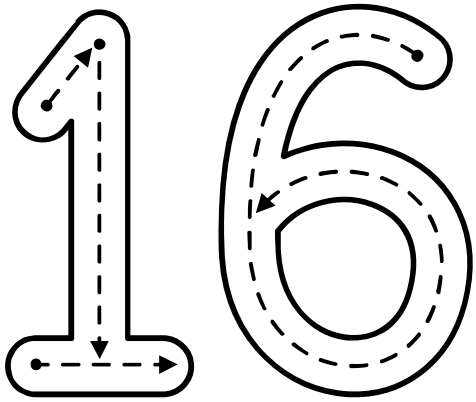

Encuentra el 16

14	16	14	16	10
13	14	16	14	16
19	16	10	16	10

Coloca la cantidad

Repasa

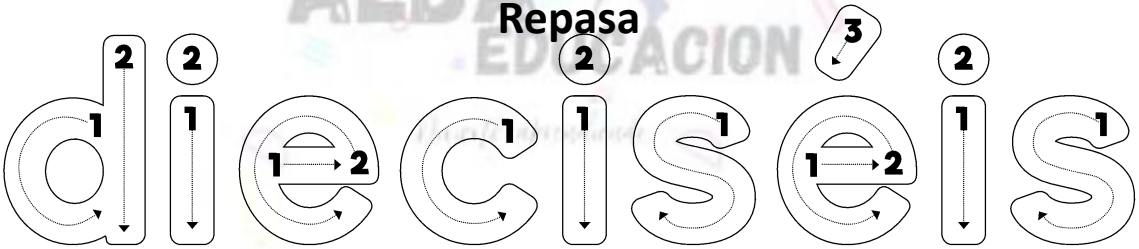

Anterior

Posterior

16

-1

+1

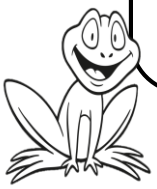

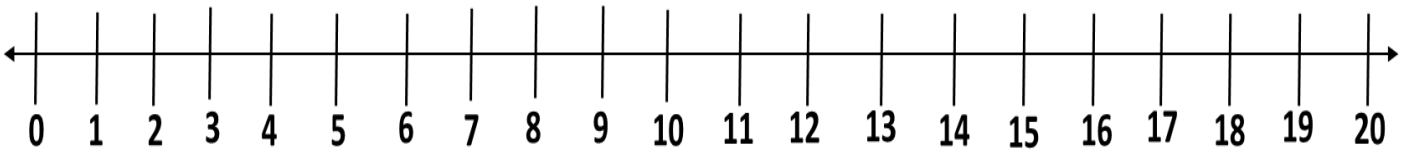

Recta Numérica

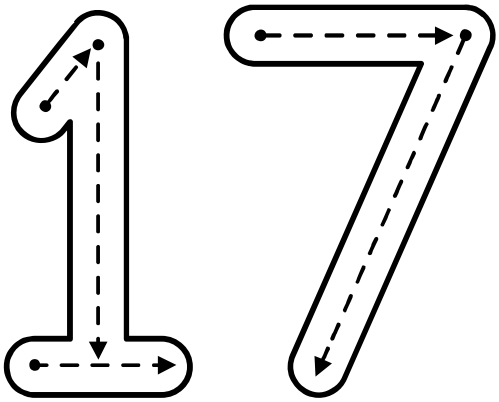

Encuentra el 17

14	17	14	17	10
13	17	12	17	18
17	14	17	14	10

Coloca la cantidad

Repasa

diecisiete

Anterior

-1

17

Posterior

+1

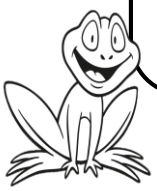

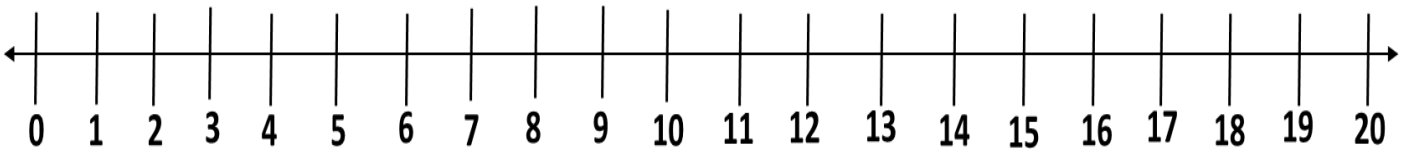

Recta Numérica

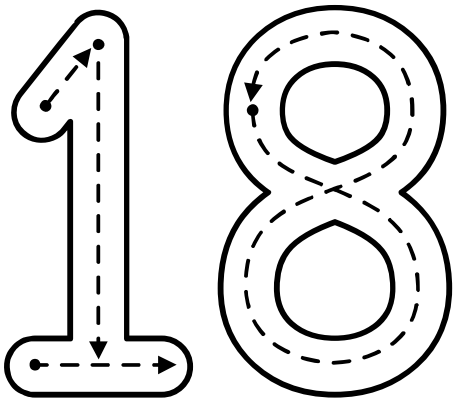

Encuentra el 18

14	18	14	18	10
13	18	12	14	18
18	14	10	18	10

Coloca la cantidad

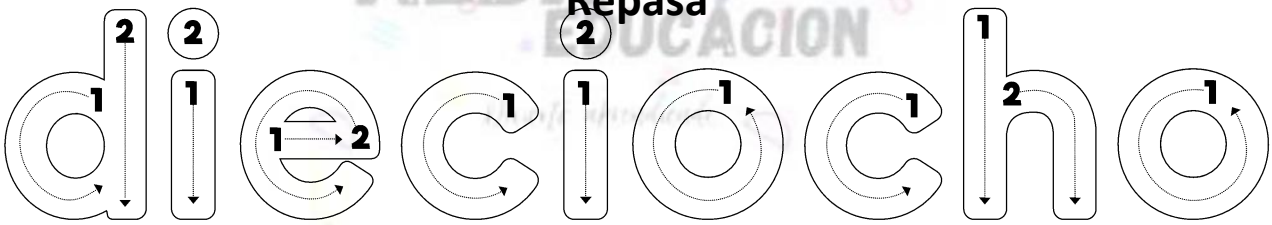

Repasa

Anterior

Posterior

18

-1

+1

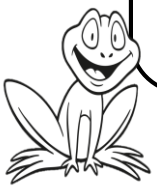

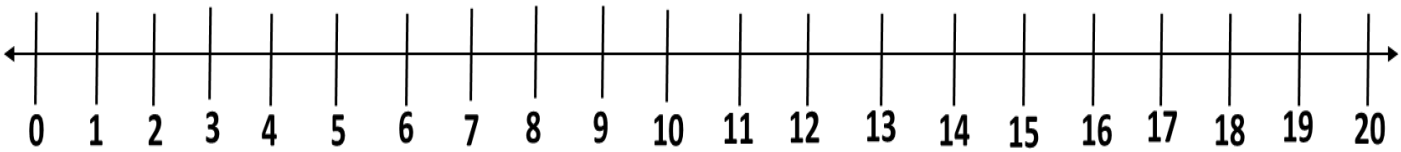

Recta Numérica

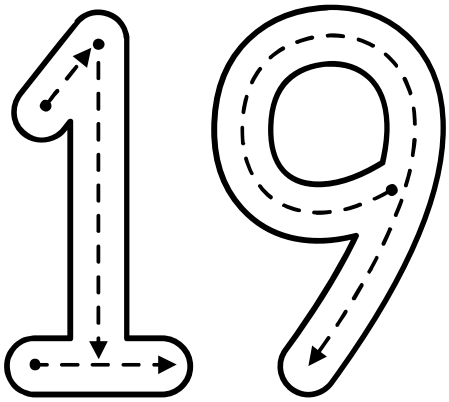

Encuentra el 19

19	13	14	19	10
13	19	12	19	18
19	14	10	19	10

Coloca la cantidad

Repasa

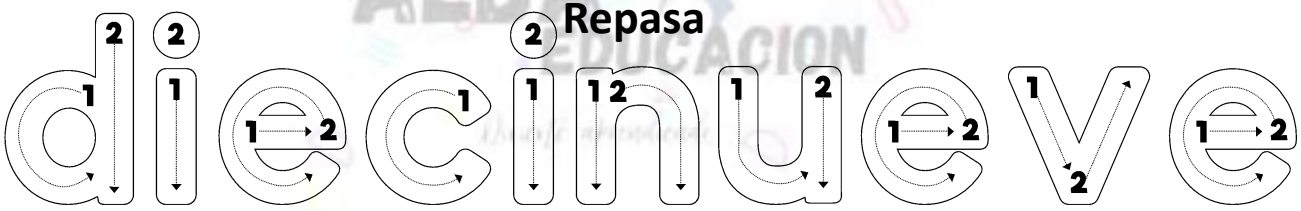

Anterior

Posterior

19

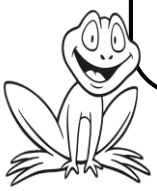

-1

+1

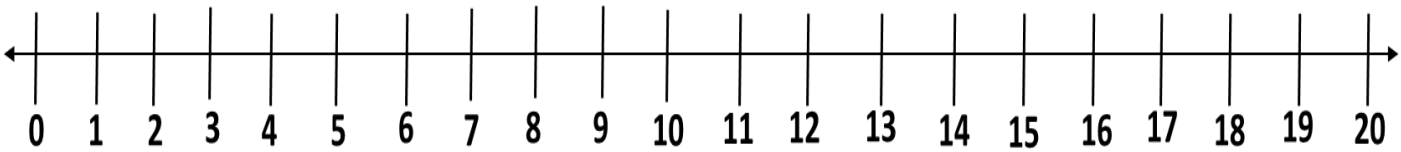

Recta Numérica

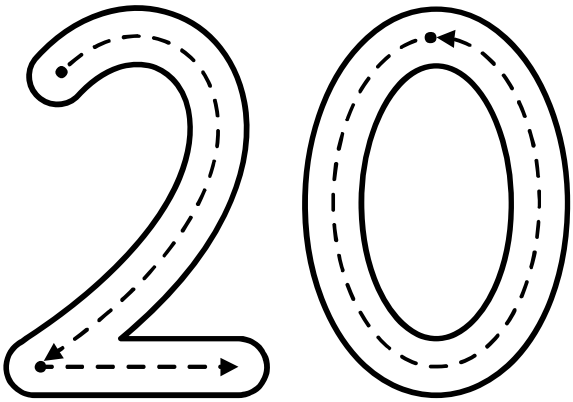

Encuentra el 20

14	20	14	13	20
13	20	12	20	18
19	14	20	14	20

Coloca la cantidad

Repasa

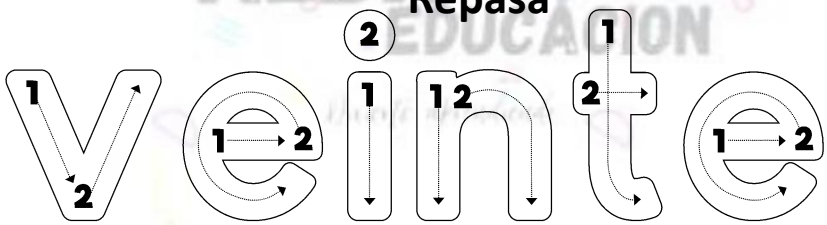

Anterior

Posterior

20

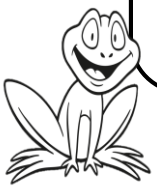

-1

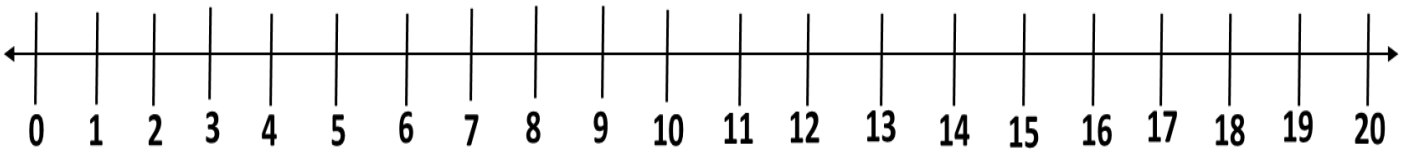

+1

Recta Numérica

*Este material es de @albaeducacion y se comparte de manera gratuita para uso personal exclusivamente .

*si compartes el material te pido que lo compartas mediante la publicación de la cuenta albaeducacion.

*si te gusta y haces uso de el material y lo muestras en redes sociales me daría mucho gusto que nos menciones.

gracias

Por formar parte de

alba educación

Síguenos en redes sociales

albaeducacion

Si esta permitido
Imprimir este documento cuantas veces sea necesario para trabajar con el material, con los niños.

No esta permitido
Modificar, alterar, revender este documento, así como quitar marcas de agua.

https://www.facebook.com/AlbaEducacion/